Ad Soyad:.....
Sınıfı:.....
Numarası:.....

SİMETRİK ŞEKİLLER | MATEMATİK

Simetri: Bir nesnenin, şeklin ya da resmin birbirine iki eş parçaya ayrılmasına simetri denir.

Örnek:

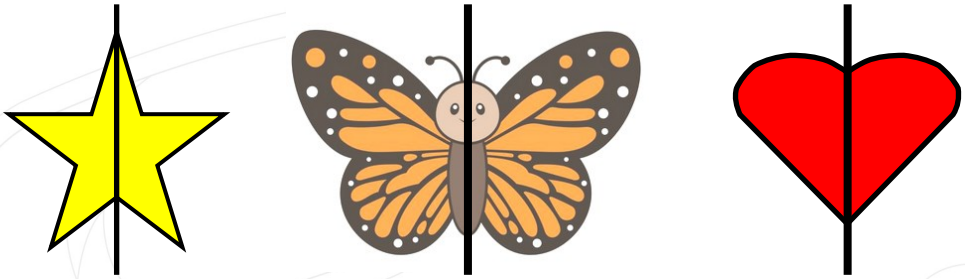

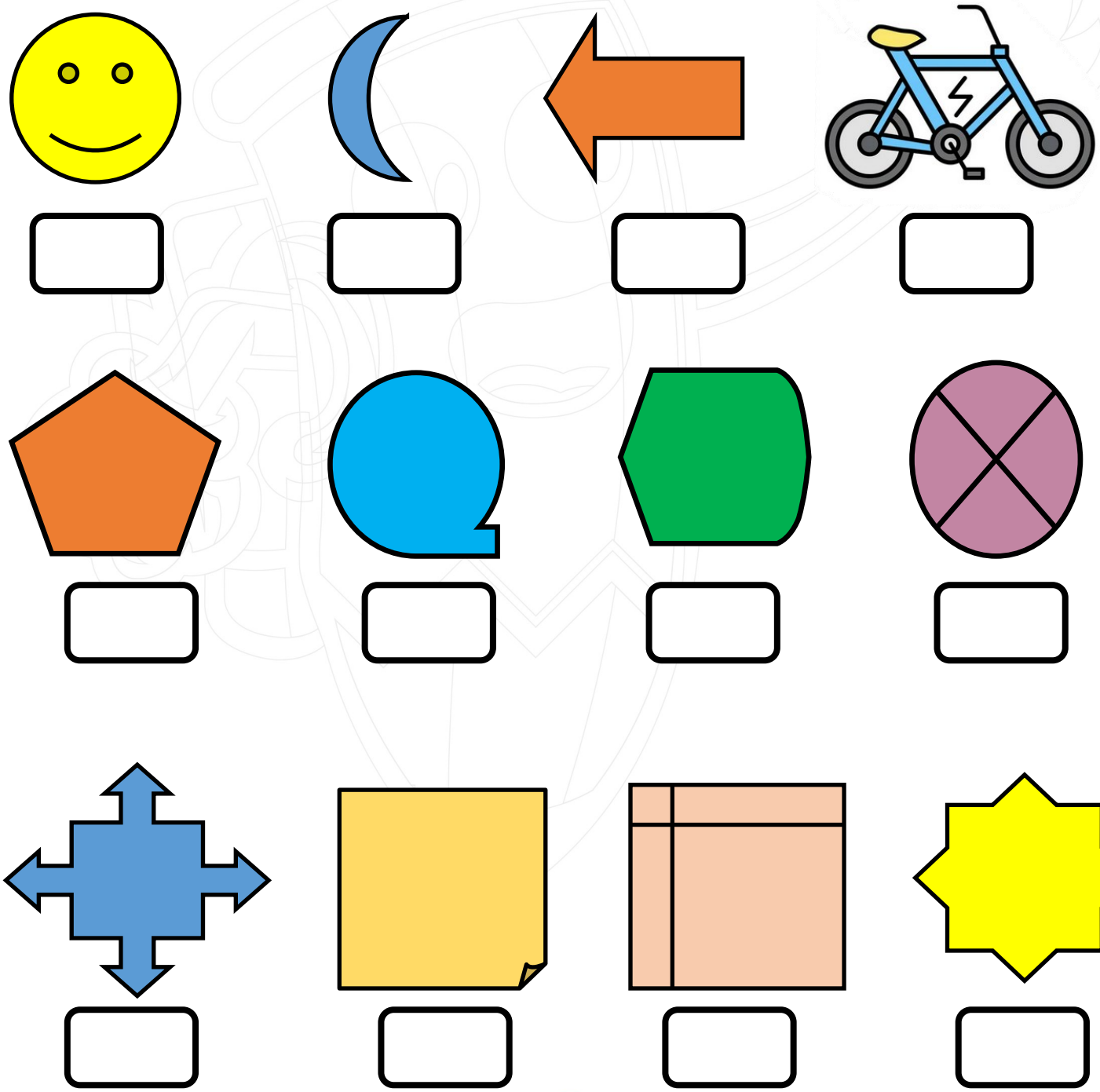

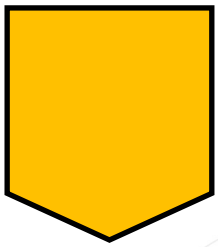

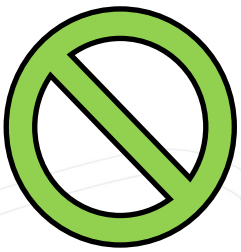

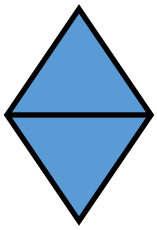

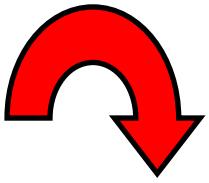

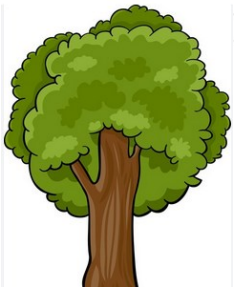

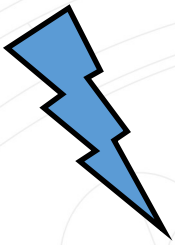

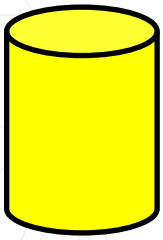

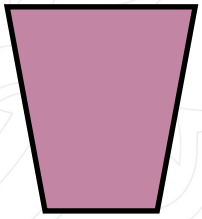

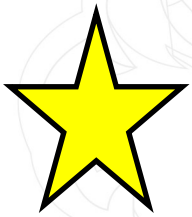

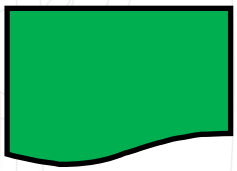

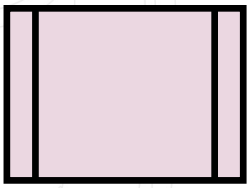

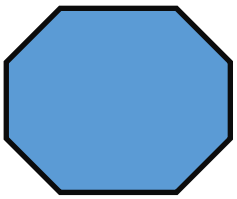

Aşağıda erilen şekillerden simetrik olan şekilleri iki eş parçaya bölüp, simetrik olmayanın altındaki kutucuğu işaretleyelim.

A D F E

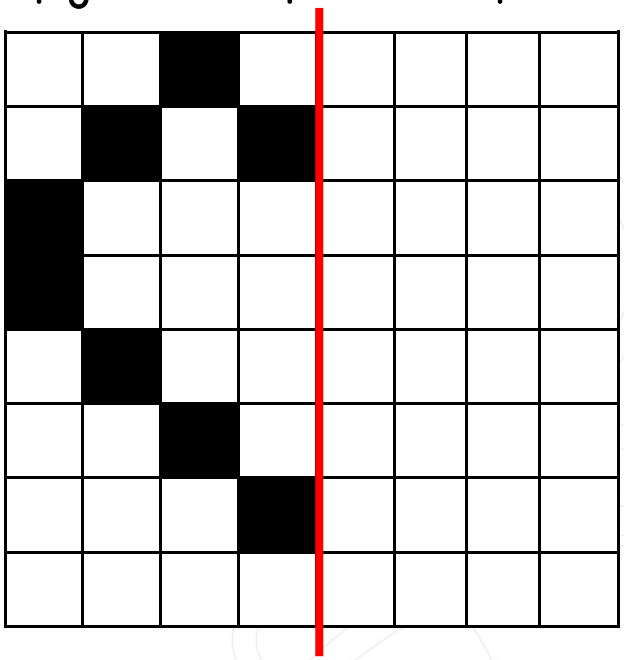

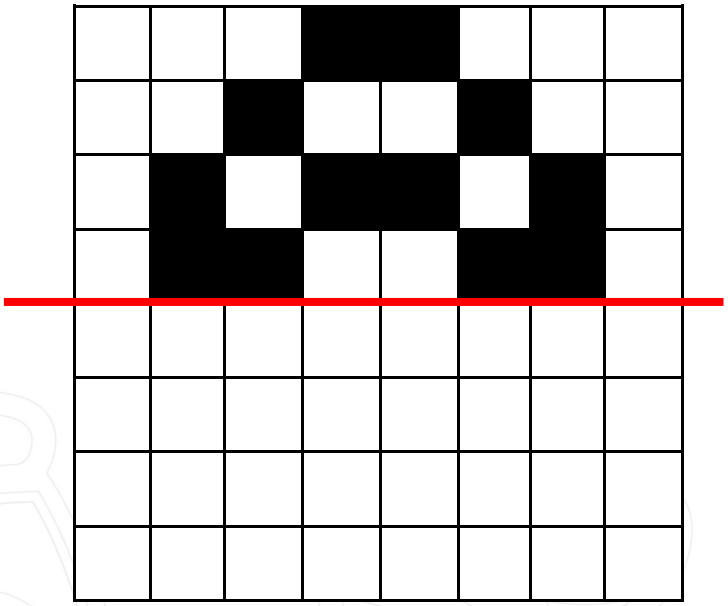

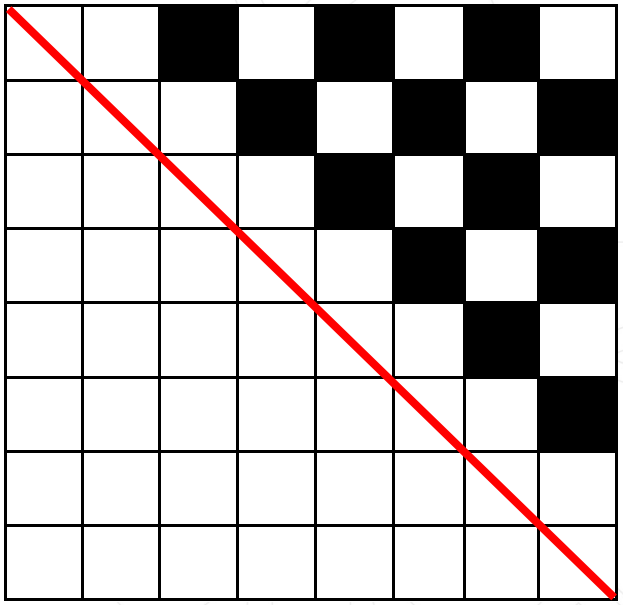

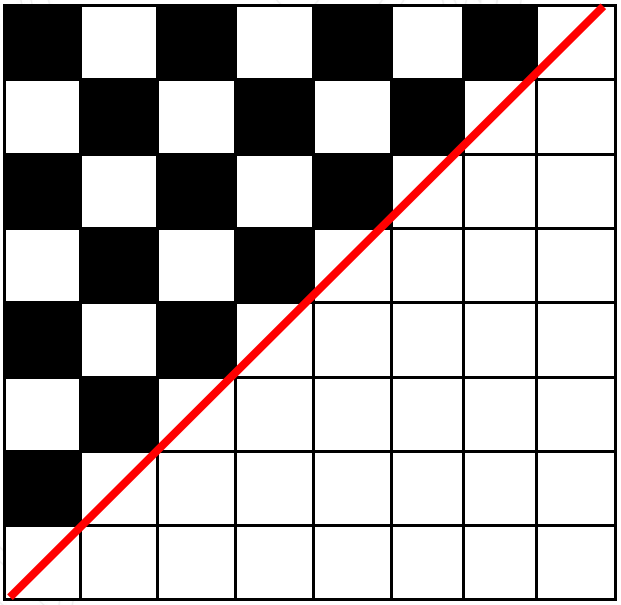

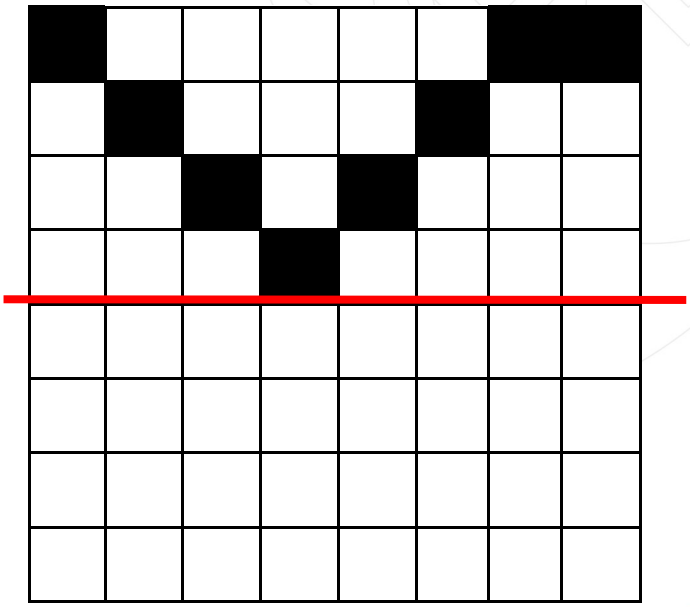

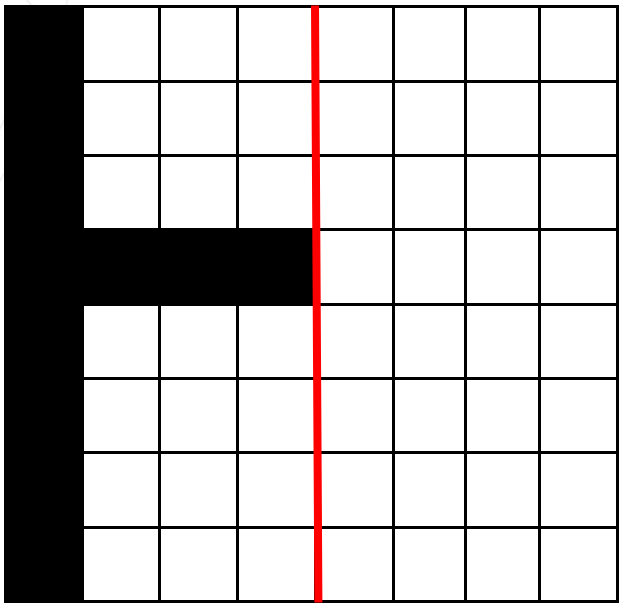

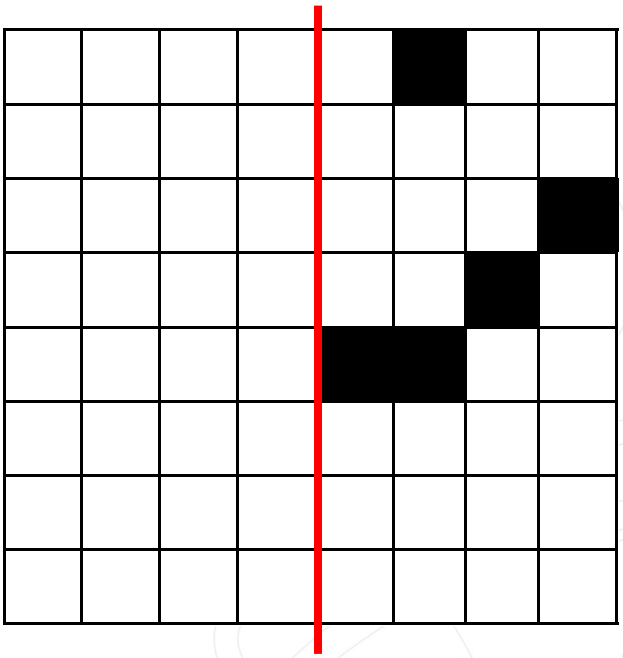

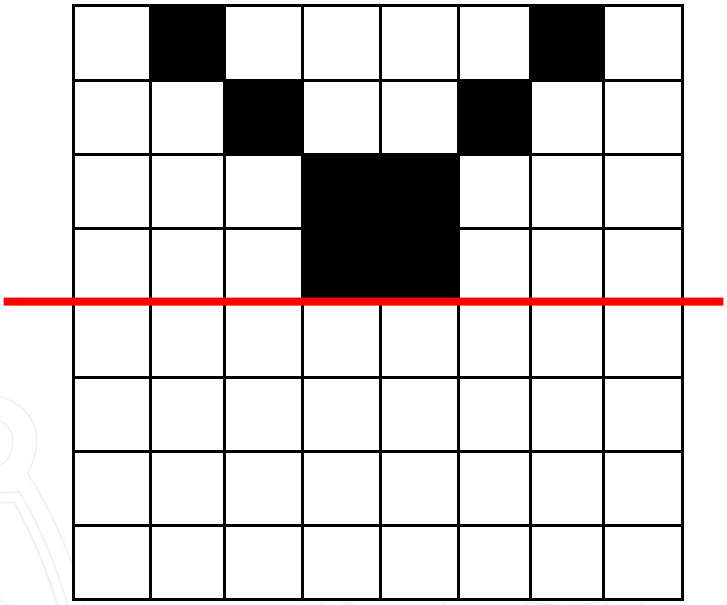

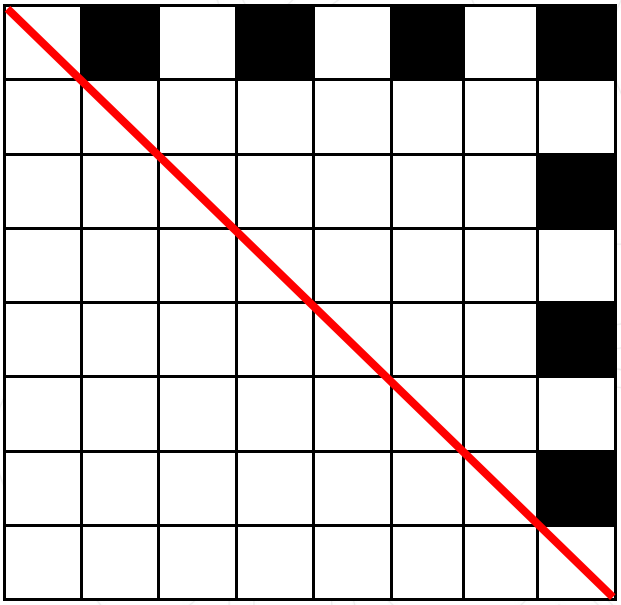

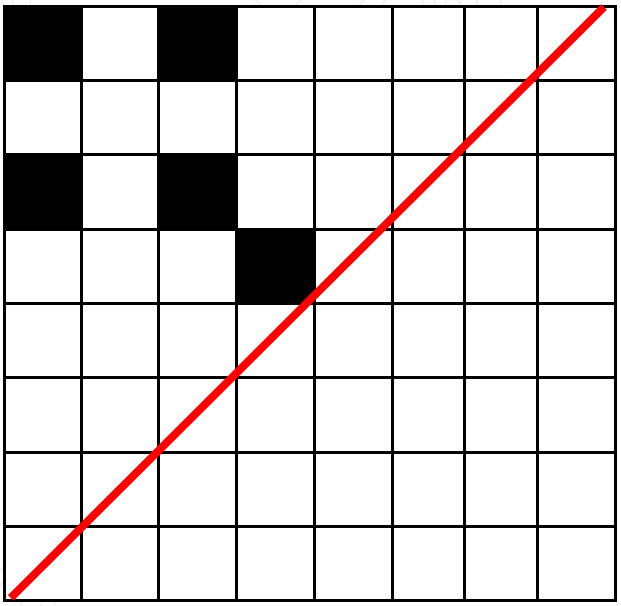

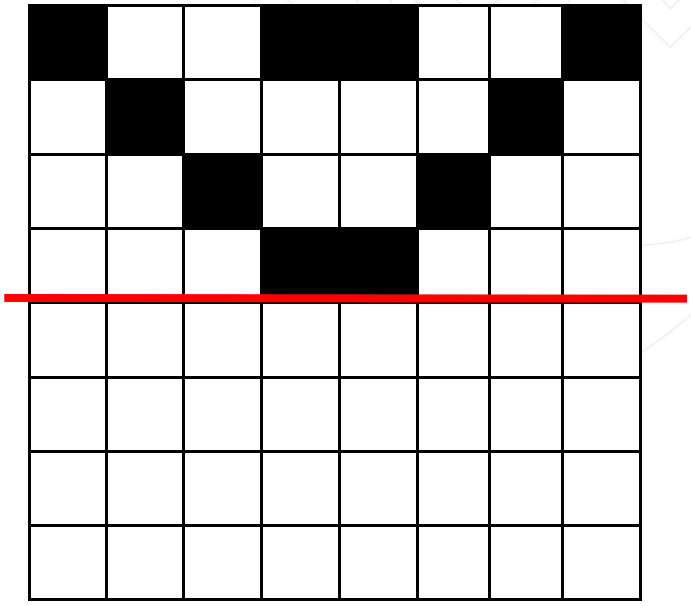

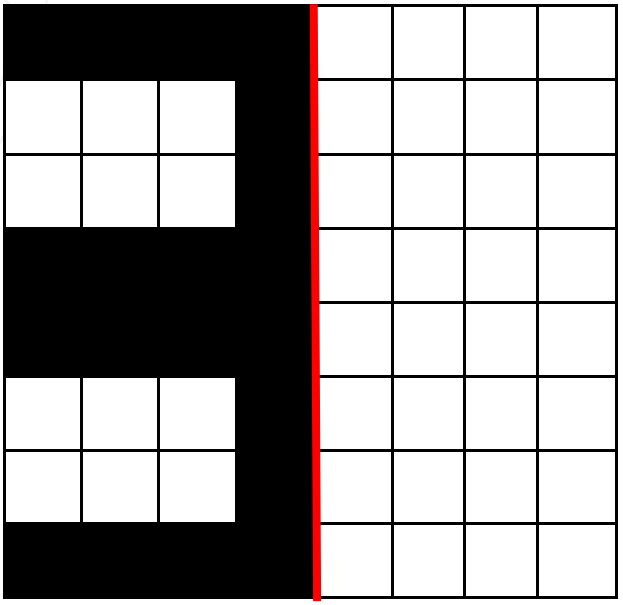

Aşağıda verilen şekillerin karşısına simetriğini oluşturalım.