KESİRLER DEĞERLENDİRME

Aşağıdaki yarım elmalardan kaç bütün elma oluşur.

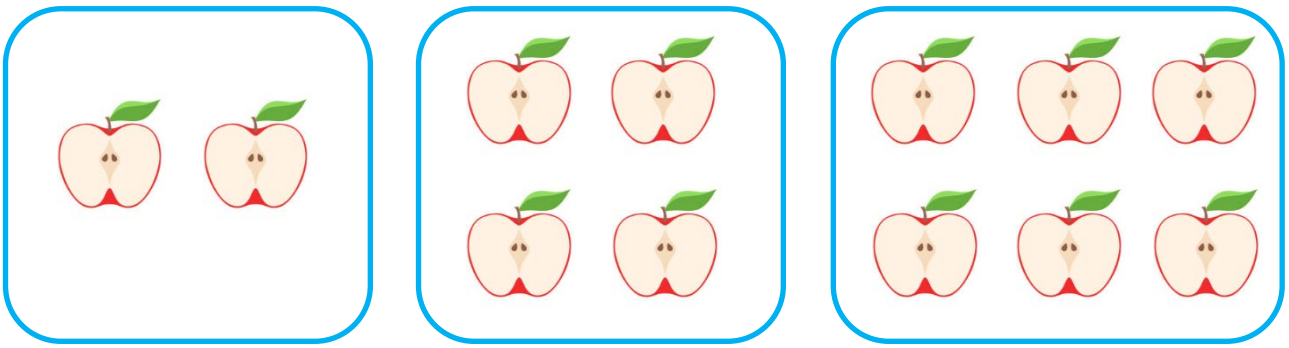

Aşağıdaki elmalardan kaç tane yarım elma oluşur.

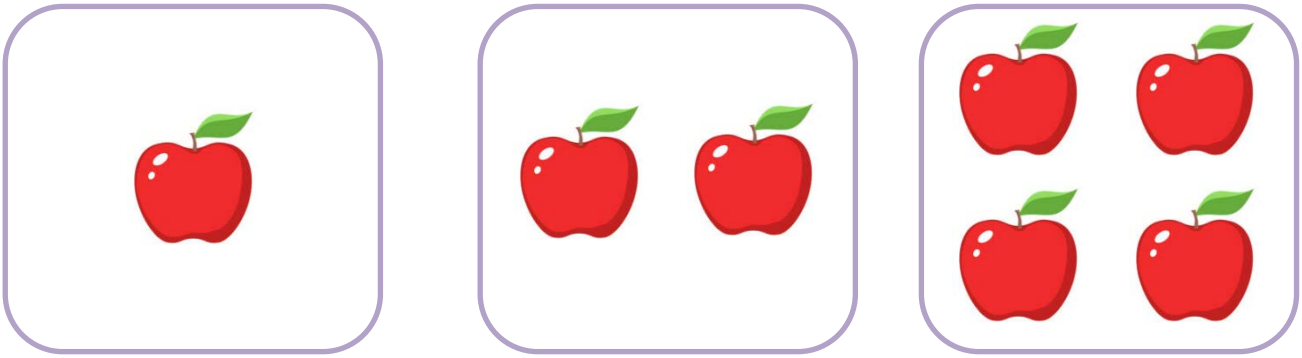

Aşağıdaki geometrik şekillerden yarısı boyalı olanları işaretleyelim.

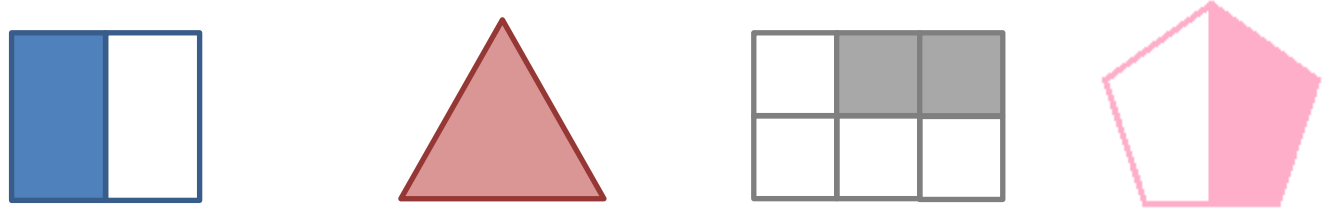

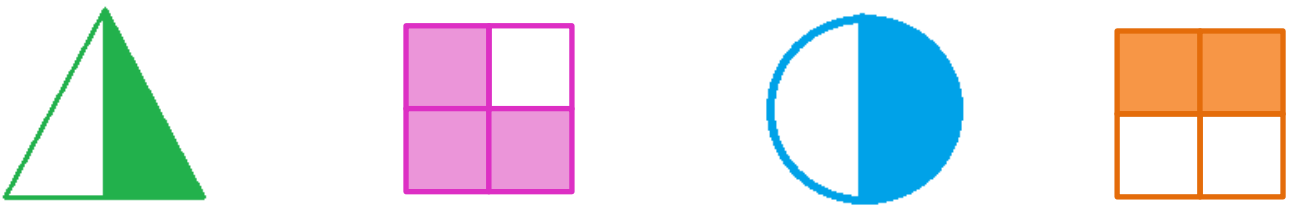

www.OkulEtkinlikleri.com