Ad Soyad:.....
Sınıfı:.....
Numarası:.....

SAAT OKUMA | MATEMATİK

Aşağıda verilen saatlerin okunuşlarını altındaki noktalı yerlere yazalım.

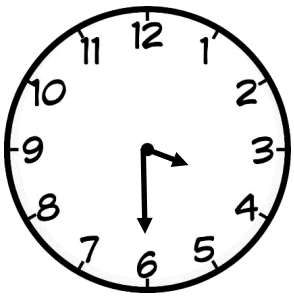	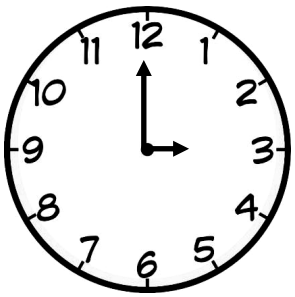	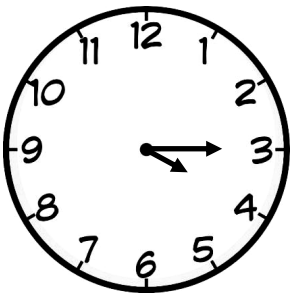	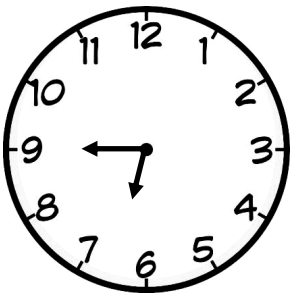
Saat 3 buçuk	.....	.....	.....
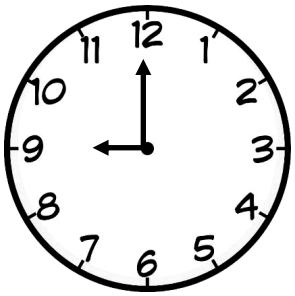	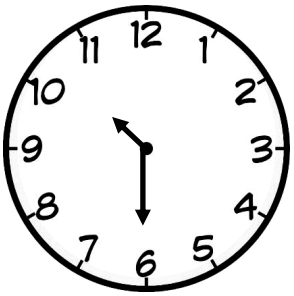	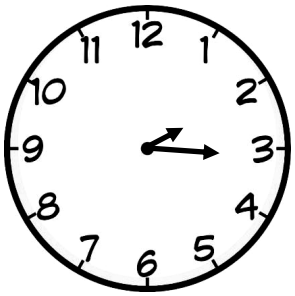	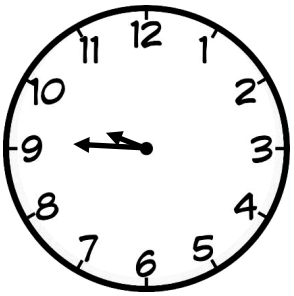
.....	.....	.....	.....

Aşağıda verilen dijital saatleri analog saatlerde gösterelim.

05.30	12.00	19.15	20.45
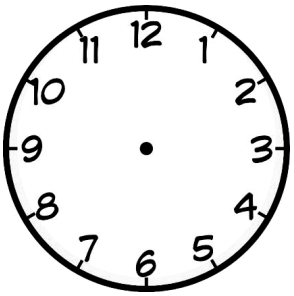	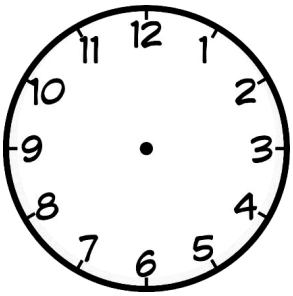	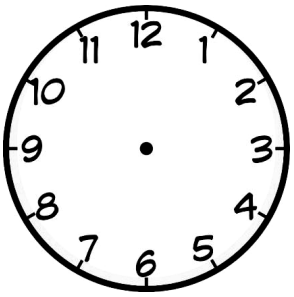	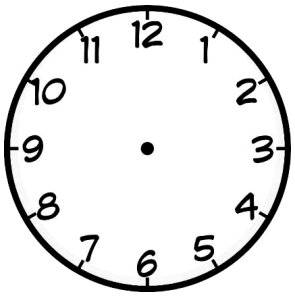
00.00	16.30	17.15	08.45
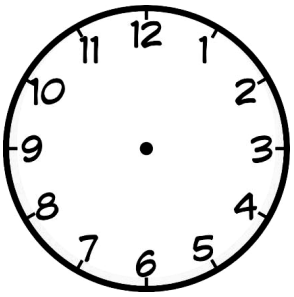	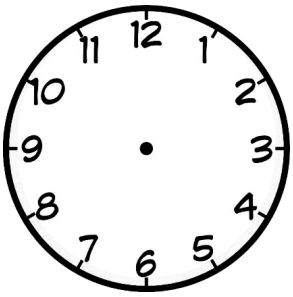	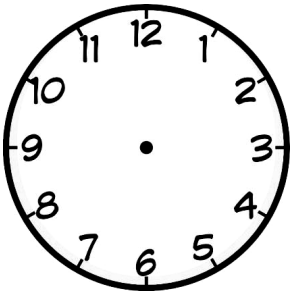	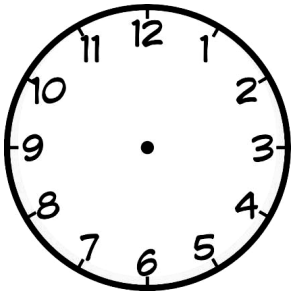

Aşağıda okunuşu verilen saatleri analog saatlerde gösterelim.

Saat 2 buçuk	Saat 3'ü çeyrek geçiyor.	Saat 20	Saat 19.30
Saat 5'e çeyrek var	Saat 13 buçuk	Saat 4	Saat 12.45

Aşağıdaki analog saatlarde gösterilen saatleri öğleden önce ve sonraki hallerini yazalım

Öğleden önce: Öğleden önce:	Öğleden önce: Öğleden önce:	Öğleden önce: Öğleden önce:	Öğleden önce: Öğleden önce:
Öğleden önce: Öğleden önce:	Öğleden önce: Öğleden önce:	Öğleden önce: Öğleden önce:	Öğleden önce: Öğleden önce: