Geometrik örüntüler

AKLIMDA !

Geometrik Örüntüler

- Belli bir kurala dizilmiş sayı ve şekiller örüntü oluşturur.
- Bir örüntüde eksik bırakılan ögeyi belirlemek için öncelikle örüntünün kuralını belirlemek gerekir.

Etkinlik: Aşağıdaki geometrik örüntülerin kuralını belirleyip örnekteki gibi altına yazalım.

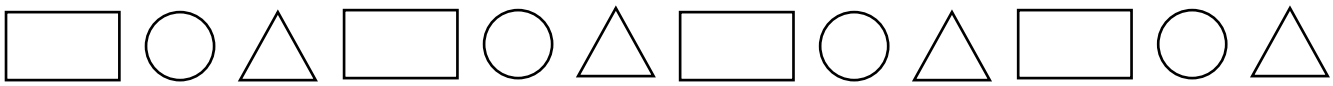

Örüntünün Kuralı: Bir dikdörtgen, bir çember, bir üçgen

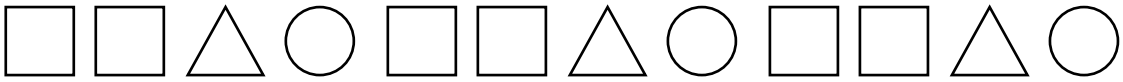

Örüntünün Kuralı:.....

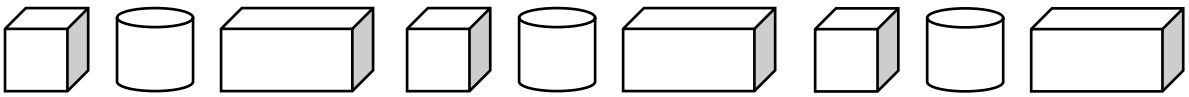

Örüntünün Kuralı:.....

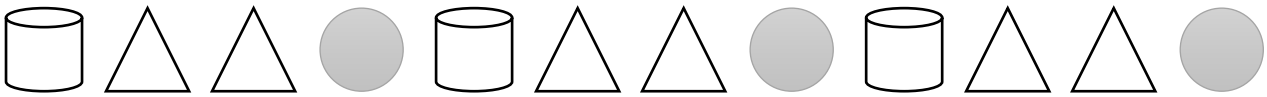

Örüntünün Kuralı:.....

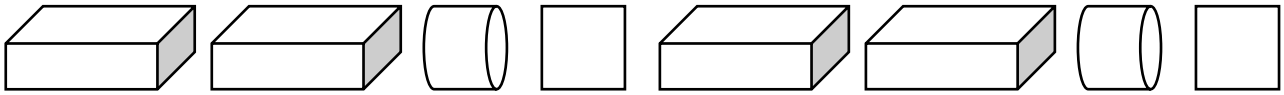

Örüntünün Kuralı:.....

Eksik Olanı Bulalım

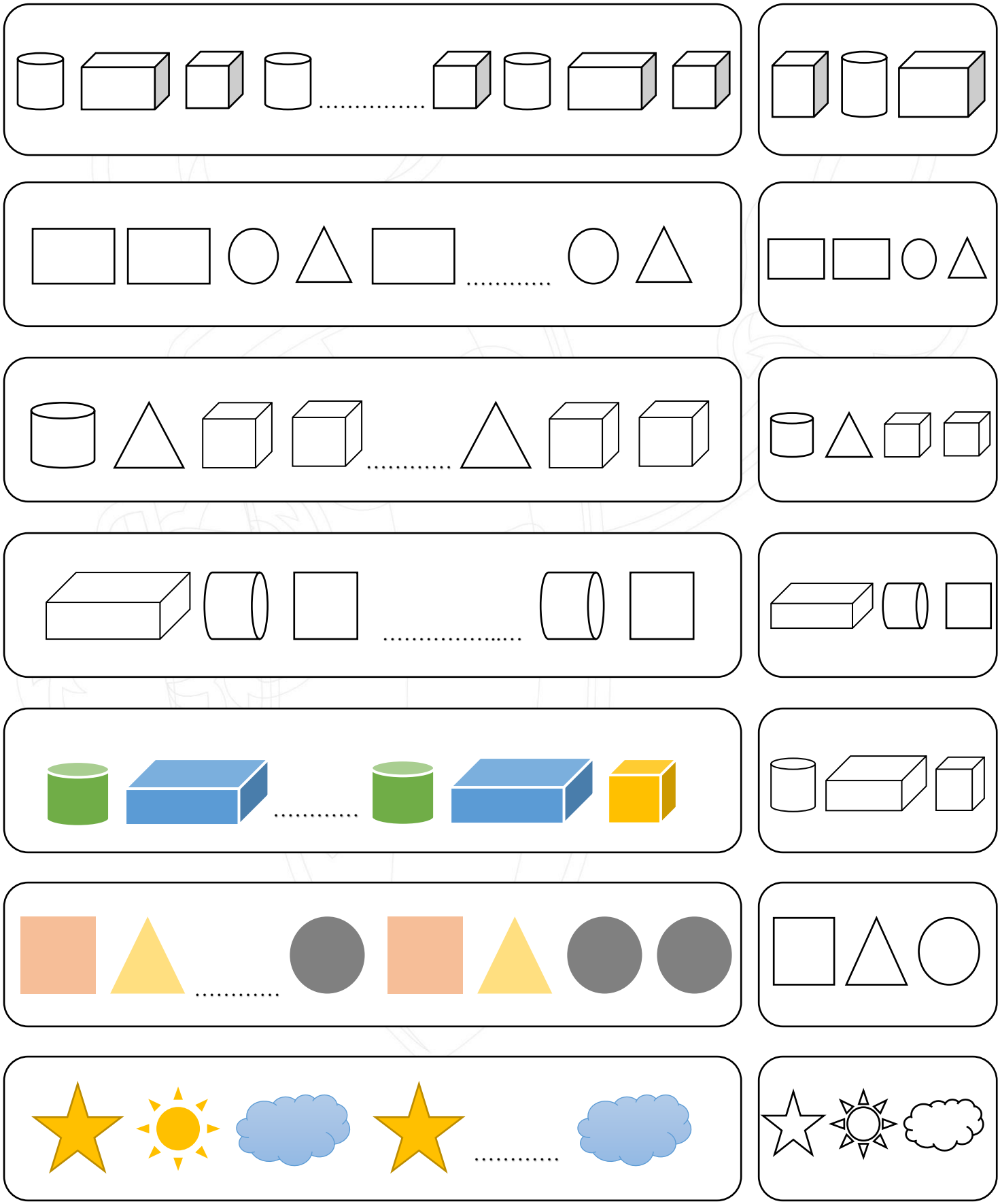

Etkinlik: Aşağıdaki örüntülerde eksik bırakılan ögeyi bulup boyayalım.

Örüntü Oluşturalım

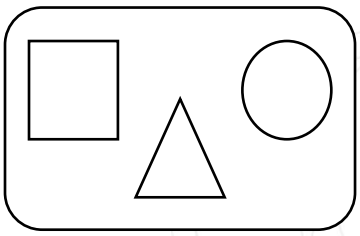

Etkinlik: Verilen şekillerle örüntüler oluşturalım. Kuralını yazalım.

.....

Örüntünün Kuralı:.....

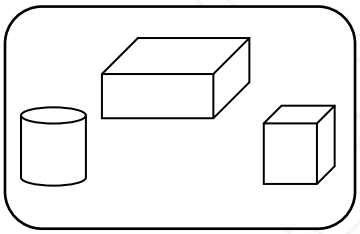

.....

Örüntünün Kuralı:.....

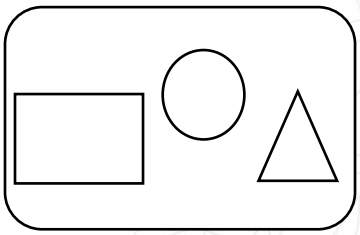

.....

Örüntünün Kuralı:.....

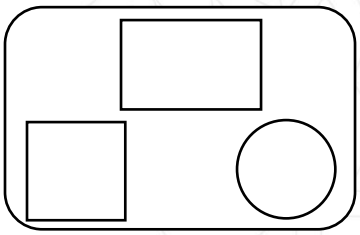

.....

Örüntünün Kuralı:.....

A B C

.....

Örüntünün Kuralı:.....

1 2 3

.....

Örüntünün Kuralı:.....